[redacted]

Twenty-Sixth Annual Mathematics Tournament
April 15, 2023
Morning Component

Good morning!

Please do NOT open this booklet until given the signal to begin.

There are 40 multiple choice questions. Answer the questions on the electronic grading form by giving the best answer to each question.

The scoring will be done by giving one point for each question answered correctly and zero points for each question answered incorrectly or left blank. Thus, it is to your advantage to answer as many questions as possible, even if you have to guess. If there is a tie, question number 29 will be used again as a tie-breaker.

This test was designed to be a CHALLENGE. It is di cult, and you may not have time to complete all questions. Do not worry if you are unable to answer several of the questions. Instead, we hope that you will obtain satisfaction from those questions which you ARE able to answer.

You may write in the test booklet. You may keep your test booklet and any of your scrap papers. Only the electronic grading form will be collected and graded.

Good luck!

Do Not Open Until Signaled

If you need this document in another format, please email minsu.kim@ung.edu or call 678-717- 3546.

3. Compute the following limit, if it exists:

$$\lim_{x \to 0} \frac{|x|}{x} \quad 5e^x + 6 \quad :$$

(a) 1

(b) Does not exist

(c) -1

(d) 0

(e) None of the above

4. Suppose a and b are real numbers such that $\lim_{x \to 0} \frac{\sin^2 x}{e^{ax} \quad bx \quad 1} = \frac{1}{2}$. Determine all possible ordered pairs $(a; b)$.

(a) $(2; 2)$

(b) $(1; 1)$ and $(2; 2)$

(c) $(\ \ 1; \ \ 1)$ and $(1; 1)$

(d) $(2; 2)$ and $(\ \ 2; \ \ 2)$

(e) None of the above

5. Compute $\lim_{x \to 0} (\ln|x| \quad \ln|\sin(x)|)$.

(a)

(b) 0

(c) 1

(d) e

(e) None of the above

If you need this document in another format, please email minsu.kim@ung.edu or call 678-717- 3546.

6. Compute $\lim_{x! \ 0} f^{0}(x)$ given f

9. Find the value of a that would make the function continuous for x in $\mathbb{R}$. $\mathbb{R}$ is the set of real numbers. $f(x) = \begin{cases} \dfrac{\sin(x)}{x\cos(x)} & x \neq 0 \\ a & x = 0 \end{cases}$.

   (a) 1

   (b)

   (c) 0

   (d) There is no number

   (e) None of the above

10. If $f(x) =$ (

12. Let $f(x) = \dfrac{x^{n+1}}{n+1}$, where n is a positive whole number. Find $f^{(n)}(x)$. $f^{(n)}(x)$ represents the n-th derivative of f with respect to x.

    (a) $n \quad x$

    (b) $(n+1) \quad x$

    (c) $n! \quad x$

    (d) $(n+1)! \quad x$

    (e) None of the above

13. Suppose that h is the composition of functions f with g; i.e., $h = f \quad g$ or $h(x) = f(g(x))$. If $f'(2) = 6$; $f(1) = 4$; $g(1) = 2$; and $g'(1) = \quad 2$, nd $h'(1)$.

    (a) 12

    (b) 8

    (c) 24

    (d) 16

    (e) None of the above

14. Let $f(x) = \dfrac{4x+3}{x+2}$. Find $f^{\ 1\ \prime}(9)$.

    (a) 5

    (b) 0

    (c) 5

    (d) $\dfrac{1}{5}$

    (e) None of the above

If you need this document in another format, please email minsu.kim@ung.edu or call 678-717- 3546.

18. Let N be the line normal to the graph of $y = x^2$ at the point $(\ \ 2; 4)$. At what other point does N meet the graph?

(a) $\frac{3}{2}; \frac{9}{4}$

(b) $\frac{7}{4}; \frac{49}{16}$

(c) $\frac{9}{4}; \frac{81}{16}$

(d) $\frac{11}{4}; \frac{121}{16}$

(e) None of the above

19. Consider the function $f(x) = a\sin(x) \quad \tan(x)$ de ned on $[0; \ =2)$. Find a such that the function has an in ection point at $\frac{}{3}$.

(a) 16

(b) $\frac{16}{3}\frac{p}{3}$

(c) 16

(d) $16\frac{p}{3}$
2

(e) None of the above

20. If $f(1) = 10$ and $f^{0}(x) \quad 2$ for $1 \quad x \quad 4$, what is the smallest possible value of $f(4)$?

(a) 8

(b) 10

(c) 14

(d) 16

(e) None of the above

If you need this document in another format, please email minsu.kim@ung.edu or call 678-717- 3546.

21. Curve C is described by the equation $0.25x^2 + y^2 = 9$. Determine the y coordinate(s) of the point(s) on the curve C whose tangent lines have slope equal to 1.

(a) $\frac{5\sqrt{3}}{3}$

(b) $\frac{5\sqrt{3}}{3}$

(c) $\frac{3\sqrt{5}}{5}$ and $\frac{3\sqrt{5}}{5}$

(d) $\frac{5\sqrt{3}}{3}$ and $\frac{5\sqrt{3}}{3}$

(e) None of the above

22. A model for the cost, in dollars, of producing x units of an electronics item is:

$$C(x) = 1000 \quad 5x + \frac{1}{10}x^2; \quad 0 \quad x \quad 300.$$

Find the cost per unit when the average cost is minimized.

(a) \$15.00

(b) \$25.00

(c) \$37.50

(d) \$100.00

(e) None of the above

If you need this document in another format, please email minsu.kim@ung.edu or call 678-717- 3546.

23. Let f be a continuous one-to-one function, such that $f(1) = 3$ and $f(7) = 8$. Assume $\int_1^7 f(x)\,dx = 31$. Calculate $\int_3^8 f^{-1}(x)\,dx$.

(a) 20

(b) 21

(c) 22

(d) Not enough information

(e) None of the above

24.

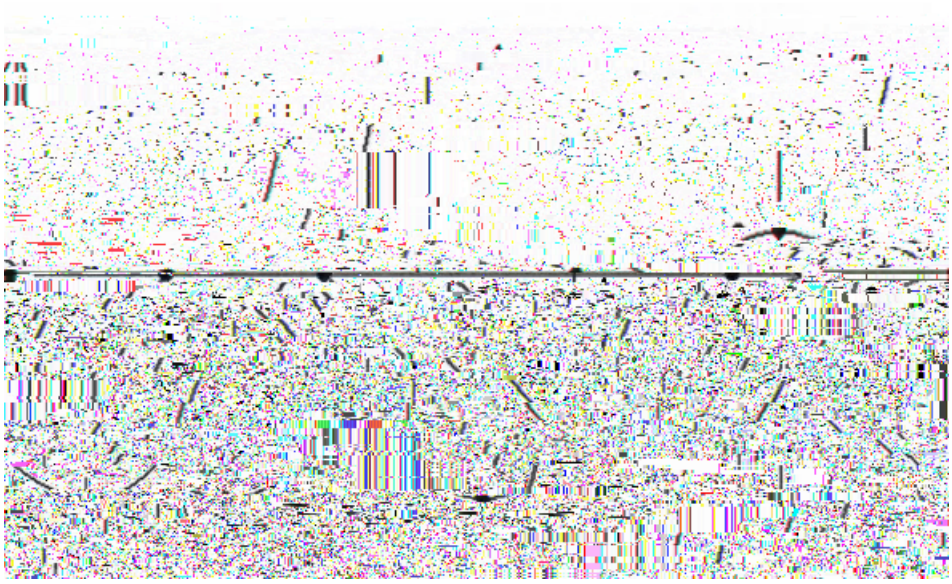

The graph of a polynomial function f is shown below. If f' is the rst derivative of f, then nd the remainder when $f'(x)$ is divided by $x - b$.

(a) 0

(b) 1

(c) 2

(d) 3

(e) None of the above

If you need this document in another format, please email minsu.kim@ung.edu or call 678-717- 3546.

28. Find the average value of $f(x) = \sin(x)\cos^4(x)$ over the interval $[0; \ ]$.

(a) $\frac{2}{5}$

(b) $\frac{1}{5}$

(c) $\frac{2}{5}$

(d) $\frac{1}{5}$

(e) None of the above

Reminder

Question 29 will be used as a tie-breaker, if necessary.

29. Find the value of a such that $\int_a \frac{\cos(x)}{x} \quad \frac{\sin(x)}{x^2} \, dx = \quad 1$.

(a) 0

(b) $\frac{}{2}$

(c) $\frac{}{3}$

(d)

31. Which of the following integrals will yield the volume generated by rotating the region bounded by $y = x^2$ and $y = 2 \quad x^2$ about the line $x = 1$?

(a) $2 \int_{1}^{1} (1 \quad x)(2 \quad 2x^2)\,dx$

(b) $2 \int_{1}^{1} (1 \quad x^2)^2\,dx$

(c) $2 \int_{0}^{1} x(2 \quad x^2)\,dx$

(d) $2 \int_{1}^{1} (2 \quad 2x^2)^2 \quad x^2 \;\; dx$

(e) None of the above

32. Determine the volume swept out by the region enclosed by the graph of $9x^2 + 4y^2 \quad 36x = 0$ when this region is rotated about the line $x = \quad 2$.

(a) $24 \;\; ^2$ cubic units

(b) $36 \;\; ^2$ cubic units

(c) $48 \;\; ^2$ cubic units

(d) $60 \;\; ^2$ cubic units

(e) None of the above

33. Compute the integral $\int \frac{3x^2 + 2}{x^6 + 4x^4 + 2x^3 + 4x^2 + 4x + 1}\,dx.$

(a) $\frac{3}{x^4 + 6x \quad 7} + C$

(b) $\frac{1}{x^3 + 2x + 1} + C$

(c) $\ln \; x^6 + 4x^4 + 2x^3 + 4x^2 + 4x + 1 \; + C$

(d) $\frac{(3x^2 + 2)^2}{2} + C$

(e) None of the above

If you need this document in another format, please email minsu.kim@ung.edu or call 678-717- 3546.

34. Compute the integral $\int_{1}^{4} \frac{dx}{\sqrt{x}(3+\sqrt[4]{x})}$.

(a) $16 + 12\ln\frac{4}{3+\sqrt{2}}$

(b) $4\sqrt{2} \quad 4 + 12\ln\frac{4}{3+\sqrt{2}}$

(c) $4\sqrt{2} + 12\ln\frac{3+\sqrt{2}}{4}$

(d) $12\ln(3+\sqrt{2})$

(e) None of the above

35. $\int_{2}^{4} \frac{xdx}{\sqrt{|9 \quad x^2|}} = \sqrt{5} + \sqrt{a}$, where $a =$ _____

(a) 0

(b) 5

(c) 7

(d) 12

(e) None of the above

36. A cable is hanging over the side of a 50-foot building. The end of the cable is 2 feet above the ground. The cable weighs 5 pounds per foot. How much work will be done to raise the cable to the roof?

(a) At most 5,000 pound feet.

(b) More than 5,000 pound feet but at most 10,000 pound feet.

(c) More than 10,000 pound feet but at most 20,000 pound feet.

(d) More than 20,000 pound feet.

(e) None of the above

If you need this document in another format, please email minsu.kim@ung.edu or call 678-717- 3546.

37. Consider the area bounded by the graph of $y = \cos(x)$ and the x-axis over the domain $\left[-\frac{\pi}{2}, \frac{\pi}{2}\right]$. Determine the value $k \in \left[-\frac{\pi}{2}, \frac{\pi}{2}\right]$ such that the line $x = k$ splits the total area into two parts where the area on the left is three times the area on the right.

(a) $\frac{\pi}{12}$

(b) $\frac{\pi}{6}$

(c) $\frac{\pi}{4}$

(d) $\frac{\pi}{3}$

(e) None of the above

38. You are standing on a road that intersects a railroad track at right angles, one-quarter of a mile from the intersection. You observe that the distance between you and an approaching train is decreasing at a constant rate of 25 miles per hour. How far from the intersection is the train when its speed is 40 miles per hour?

(a) 0 miles

(b)tra((a5e693r7495.645 (tersection)47 (t)-.rate)-3[ntyou and-axo3253S6(y)295.758 591.445 cm 0.oFsr17 e

39.

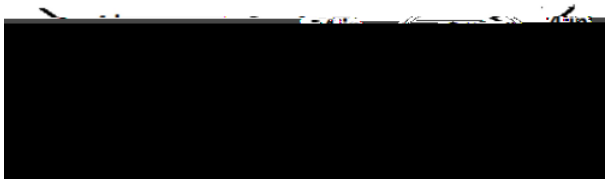

A rain gutter is to be constructed using a piece of aluminum, 12 inches wide. After marking a length of 4 inches from each edge, the piece of aluminum is bent up at an angle as shown. Find the angle , in radians, that will maximize the cross-sectional area of the rain gutter.

(a) $\frac{}{6}$

(b) $\frac{}{5}$

(c) $\frac{}{4}$

(d) $\frac{}{3}$

(e) None of the above

40.

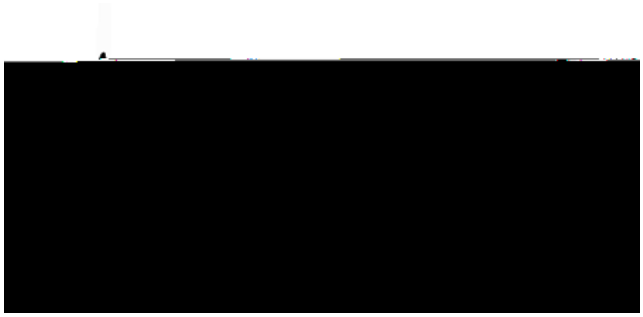

In the gure below, half a period of $\sin(x)$ from 0 to is split into two regions of equal area by a line through the origin. The line and the sine function intersect at a point whose x coordinate is K. What equation does K satisfy?

(a) $K\sin(K) + 2\cos(K) = 0$

(b) $\cos(K) = K\sin(K)$

(c) $K\cos(K) = \sin(K)$

(d) $(2 + K)\sin(K) + 2\cos(K) = 0$

(e) None of the above

If you need this document in another format, please email minsu.kim@ung.edu or call 678-717- 3546.